Multiply by drawing an array

Grade 3 Multiplication Worksheet

For each multiplication equation, draw a table of boxes and solve the equation.

6 x 3 = __

5 x 5 = __

6 x 5 = __

3 x 6 = __

Multiply by drawing an array

Grade 3 Multiplication Worksheet

For each multiplication equation, draw a table of boxes and solve the equation.

6 x 3 = 18

5 x 5 = 25

6 x 5 = 30

3 x 6 = 18
